ECE 732
Homework 3

This problem investigates crop circles and their 2D Fourier transforms. Four crop circle images are depicted below, along with their four Fourier transforms. The images and transforms are in a random order. Decide Fourier transform matches with which image and explain your answer.

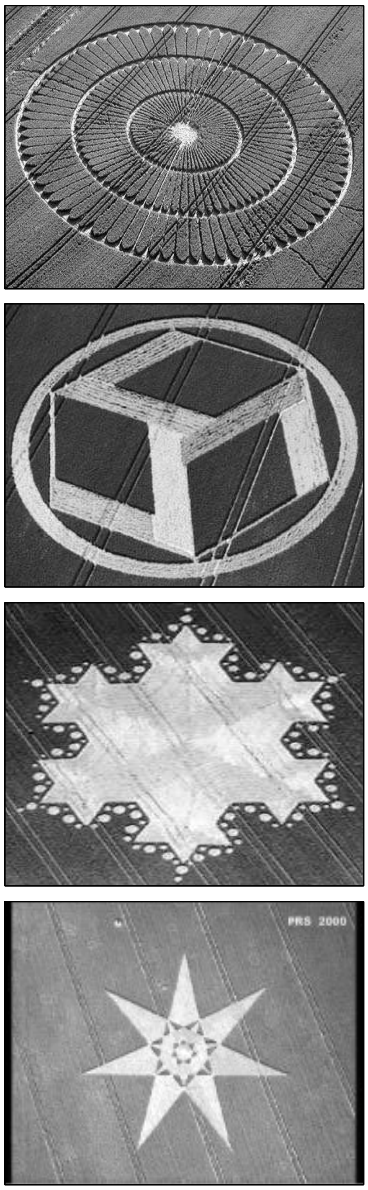

images

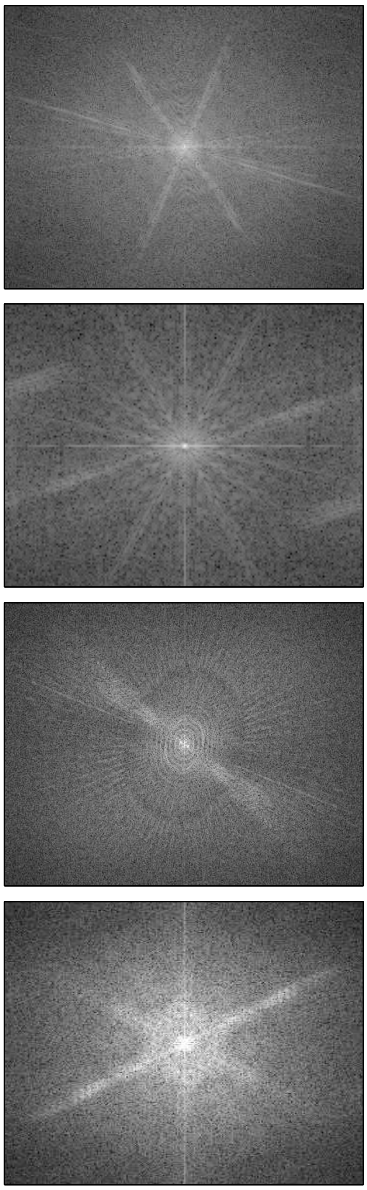

Fourier transforms (log-magnitude)